www.vuplanet.com

To show the parts of an object, you would use a...

Select correct option:

- diagram.
- bar graph.
- line graph.
- ok pie chart.

Which term is used for the sentences missing a subject, a verb, or both but even then it is punctuated as if it were a complete sentence?

Select correct option:

- ok Sentence Fragments
- Overloaded Sentences
- Complete Sentence
- Incomplete Sentence

Which type of visual aid is three-dimensional?

Select correct option:

www.vuplanet.com

www.vuplanet.com

- Objects
- Graphs
- Graphics
- Pictures

Click here to Save Answer & Move to Next Question

Question # 4 of 10 (Start time: 02:50:19 PM) **Total Marks:** 1

What is the use of Flow Charts?

Select correct option:

ok
- Flow charts are an excellent means of representing t
- Flow charts are used to represent the predictions re
- Flow charts are used inside the organization for writi
- Flow charts are simply used to draw picture.

Question # 5 of 10 (Start time: 02:50:59 PM) **Total Marks:** 1

What is the most important aspect in using visual aids?

Select correct option:

www.vuplanet.com

www.vuplanet.com

- make the diagrams attractive
- slides should be colourful
- ok your message should be understandable for your au
- language should be idiomatic

In how many categories, Specifications can be divided?

Select correct option:

- 1
- 2
- 3
- ok 4

Question # 7 of 10 (Start time: 02:51:57 PM) **Total Marks:** 1

What is the optional part of analysis reports?

Select correct option:

- Introduction

www.vuplanet.com

www.vuplanet.com

- Discussion
- Conclusion
- ok Recommendations

'Analogy' can be defined as:

Select correct option:

- Explanation of one object or process in terms of ano
- Association of similar things or processes by groupin
- Establishment of a series of events that tells the rea
- ok None of the above

Question # 9 of 10 (Start time: 02:53:45 PM) **Total Marks:** 1

While using specialized visual aids, you need to consider……

Select correct option:

- ok reader's knowledge
- place

www.vuplanet.com

www.vuplanet.com

- space
- rehearsal

Which one of the following should be placed immediately either before or after the noun?

Select correct option:

- Misplaced Modifiers
- ok Modifiers of Nouns
- Adverb Modifiers
- Dangling Modifiers

Titles typically include both ……

Select correct option:

- a word and a phrase.
- OK a number and a description.
- a picture and a diagram

www.vuplanet.com

www.vuplanet.com

numbers and digits

For what purposes colons are used?

Select correct option:

to separate titles from subtitles

to express ratios

to introduce and emphasize lists, quotations and exp

All of the above

OK

In how many cases a pronoun can appear?

Select correct option:

1

2

3

ok

4

Apostrophes are used to form……..

Select correct option:

www.vuplanet.com

www.vuplanet.com

- the nominative case of nouns
- the objective case of nouns
- the possessive case of nouns

ok

- All of the above

Which one of the following; is the Hyphen Mark?

Select correct option:

- ---
- -

ok

- ;
- :

Question # 7 of 10 (Start time: 03:08:28 PM) **Total Marks:** 1

How many types does a sentence structure have?

Select correct option:

- One

www.vuplanet.com

www.vuplanet.com

Two

Three

ok

Four

What is meant by Paragraph Unity?

Select correct option:

ok

All ideas should relate the topic sentence

There should be a sequence

Well organized words

Precise language

Question #
\ 10 of 10 (Start time: 03:10:04 PM)

Total Marks: 1

Which of the following is discovered during the Editing Phase?

Select correct option:

Gunning's Fog Index

Writer's Block

www.vuplanet.com

www.vuplanet.com

Organizational Problems

ok

Situational Problems

MC100404032 : Nadia Kanwal

Time Left 15 sec(s)

Quiz Start Time: 04:36 PM

Question # 1 of 10 (Start time: 04:36:36 PM) **Total Marks:** 1

What type of sentence requires a question mark?

Select correct option:

a sentence having request

ok

a sentence having command

a sentence having inquiry

a sentence having entreaty

Click here to Save Answer & Move to Next Question

MC100404032 : Nadia Kanwal

Time Left 9 sec(s)

www.vuplanet.com

www.vuplanet.com

Quiz Start Time: 04:36 PM

Question # 2 of 10 (Start time: 04:38:02 PM) **Total Marks:** 1

Where do we not use comma?

Select correct option:

- to separate a dependent clause from a main clause
- to separate two independent clauses
- ok within the letters of abbreviation that can not be prc
- to separate a list

Click here to Save Answer & Move to Next Question

MC100404032 : Nadia Kanwal

Time Left 18 sec(s)

Quiz Start Time: 04:36 PM

Question # 3 of 10 (Start time: 04:39:27 PM) **Total Marks:** 1

Writers can motivate their readers to follow the instructions by:

Select correct option:

- using an inviting and supportive tone.
- telling them the importance of reading manual.

www.vuplanet.com

www.vuplanet.com

using an attractive appearance.

All of the above

ok

Click here to Save Answer & Move to Next Question

MC100404032 : Nadia Kanwal

Time Left 53 sec(s)

Quiz Start Time: 04:36 PM

Question # 5 of 10 (Start time: 04:42:22 PM) **Total Marks:** 1

Which one of the following options forms the basis for the highly precise design specifications?

Select correct option:

Configuration specification

Functional description

ok Functional Specification

Resource requirements

Click here to Save Answer & Move to Next Question

MC100404032 : Nadia Kanwal

Time Left 21 sec(s)

www.vuplanet.com

www.vuplanet.com

Quiz Start Time: 04:36 PM

Question # 6 of 10 (Start time: 04:43:12 PM) **Total Marks:** 1

Choose the option that best describes the given statement: Working far into the night in an effort to salvage her little boat.

Select correct option:

- Sentence fragment
- Comma splice
- Fused sentence
- Run- on sentence

Click here to Save Answer & Move to Next Question

MC100404032 : Nadia Kanwal

Time Left 80 sec(s)

Quiz Start Time: 04:36 PM

Question # 7 of 10 (Start time: 04:44:35 PM) **Total Marks:** 1

How many types does a sentence structure have?

Select correct option:

- One

www.vuplanet.com

www.vuplanet.com

Two

Three

ok Four

Click here to Save Answer & Move to Next Question

MC100404032 : Nadia Kanwal

Time Left 33 sec(s)

Quiz Start Time: 04:36 PM

Question # 8 of 10 (Start time: 04:44:55 PM) **Total Marks:** 1

Which sign of punctuation is used to link certain prefixes, suffixes, letters and numbers with nouns?

Select correct option:

Apostrophes

Semicolons

Quotation marks

ok Hyphens

Click here to Save Answer & Move to Next Question

www.vuplanet.com

www.vuplanet.com

MC100404032 : Nadia Kanwal

Time Left 45 sec(s)

Quiz Start Time: 04:36 PM

Question # 9 of 10 (Start time: 04:46:01 PM) **Total Marks:** 1

Choose the correct option: 'Appendix' of an analysis report usually includes…

Select correct option:

- derivation of equations
- tables of raw data
- sample equations
- All of the above

ok

Click here to Save Answer & Move to Next Question

MC100404032 : Nadia Kanwal

Time Left 11 sec(s)

Quiz Start Time: 04:36 PM

Question # 10 of 10 (Start time: 04:46:58 PM) **Total Marks:** 1

Line graphs always show the independent variable on the vertical axis.

Select correct option:

OK

- True

www.vuplanet.com

www.vuplanet.com

False

Click here to Save Answer & Move to Next Question

www.vuplanet.com

www.vuplanet.com

MC100404033 : Noreen Akram

Time Left 57 sec(s)

Quiz Start Time: 04:51 PM

Question # 1 of 10 (Start time: 04:51:00 PM) **Total Marks:** 1

Which of the following are used as the basis for test plans and user documentation?

Select correct option:

- Requirement specs
- Functional specs
- ok Design specs
- Test specs

Click here to Save Answer & Move to Next Question

MC100404033 : Noreen Akram

Time Left 69 sec(s)

Quiz Start Time: 04:51 PM

Question # 2 of 10 (Start time: 04:51:50 PM) **Total Marks:** 1

Apostrophes are used to form……..

Select correct option:

- the nominative case of nouns

www.vuplanet.com

www.vuplanet.com

the objective case of nouns

ok the possessive case of nouns

All of the above

Click here to Save Answer & Move to Next Question

MC100404033 : Noreen Akram

Time Left 31 sec(s)

Quiz Start Time: 04:51 PM

Question # 3 of 10 (Start time: 04:52:27 PM) **Total Marks:** 1

Where should we use commas in digits, counting from the right?

Select correct option:

before one digit

before groups of two digits

ok before groups of three digits

before groups of four digits

Click here to Save Answer & Move to Next Question

www.vuplanet.com

www.vuplanet.com

MC100404033 : Noreen Akram

Time Left 68 sec(s)

Quiz Start Time: 04:51 PM

Question # 4 of 10 (Start time: 04:53:38 PM) **Total Marks:** 1

In how many ways a comma splice error can be corrected?

Select correct option:

1

2

3

ok 4

Click here to Save Answer & Move to Next Question

MC100404033 : Noreen Akram

Time Left 3 sec(s)

Quiz Start Time: 04:51 PM

Question # 5 of 10 (Start time: 04:54:11 PM) **Total Marks:** 1

Which one of the following options produces a fused sentence?

Select correct option:

ok Two independent clauses run together without punc

www.vuplanet.com

www.vuplanet.com

- Two independent clauses linked with just a comma
- Replace the comma with a coordinating conjunction
- All of the above

Click here to Save Answer & Move to Next Question

MC100404033 : Noreen Akram

Time Left 49 sec(s)

Quiz Start Time: 04:51 PM

Question # 6 of 10 (Start time: 04:55:40 PM) **Total Marks:** 1

How many types does a sentence structure have?

Select correct option:

- One
- Two
- Three
- Four

ok

Click here to Save Answer & Move to Next Question

---

www.vuplanet.com

www.vuplanet.com

MC100404033 : Noreen Akram

Time Left 11 sec(s)

Quiz Start Time: 04:51 PM

Question # 7 of 10 (Start time: 04:56:36 PM) **Total Marks:** 1

How can you integrate your visual aids with your prose so that they work together harmoniously to create a single, unified message?

Select correct option:

- by introducing your visual aids in your prose
- by stating the conclusions you want your readers to
- by making your visual aids easy to find
- All of the above

Click here to Save Answer & Move to Next Question

MC100404033 : Noreen Akram

Time Left 77 sec(s)

Quiz Start Time: 04:51 PM

Question # 8 of 10 (Start time: 04:57:57 PM) **Total Marks:** 1

Which of the following is discovered during the Editing Phase?

Select correct option:

- Gunning's Fog Index

www.vuplanet.com

www.vuplanet.com

Writer's Block

ok

Organizational Problems

Situational Problems

Click here to Save Answer & Move to Next Question

www.vuplanet.com

www.vuplanet.com

MC100404033 : Noreen Akram

Time Left 67 sec(s)

Quiz Start Time: 04:51 PM

Question # 9 of 10 (Start time: 04:58:25 PM) **Total Marks:** 1

Writers can motivate their readers to follow the instructions by:

Select correct option:

- using an inviting and supportive tone.
- telling them the importance of reading manual.
- using an attractive appearance.
- ok All of the above

Click here to Save Answer & Move to Next Question

MC100404033 : Noreen Akram

Time Left 82 sec(s)

Quiz Start Time: 04:51 PM

Question # 10 of 10 (Start time: 04:58:59 PM) **Total Marks:** 1

What is meant by Paragraph Unity?

Select correct option:

- ok All ideas should relate the topic sentence

www.vuplanet.com

www.vuplanet.com

- There should be a sequence
- Well organized words
- Precise language

Click here to Save Answer & Move to Next Question

www.vuplanet.com